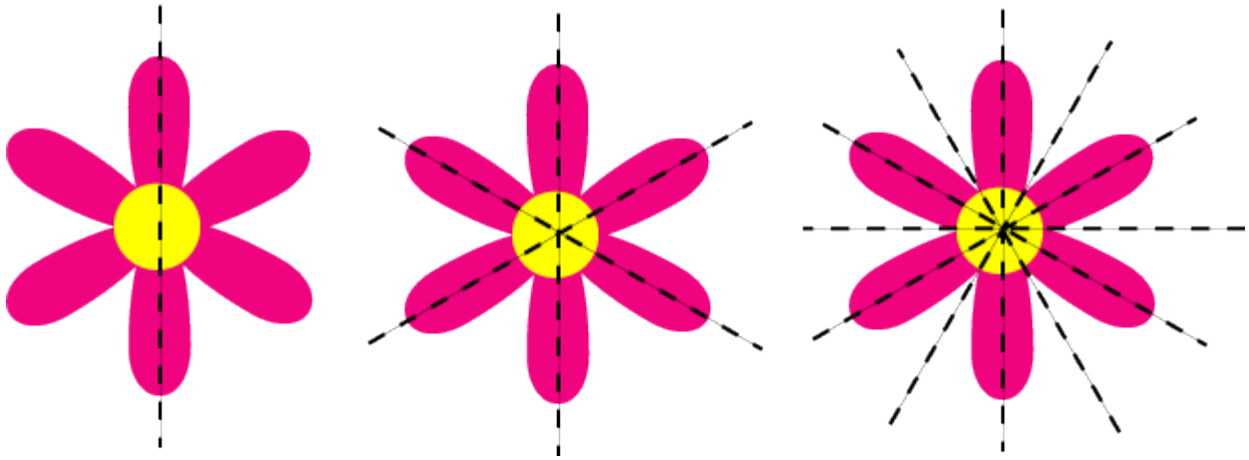

KOLIKO SIMETRAL IMAM?

KOLIKO SIMETRAL IMA SPODNJI LIK?

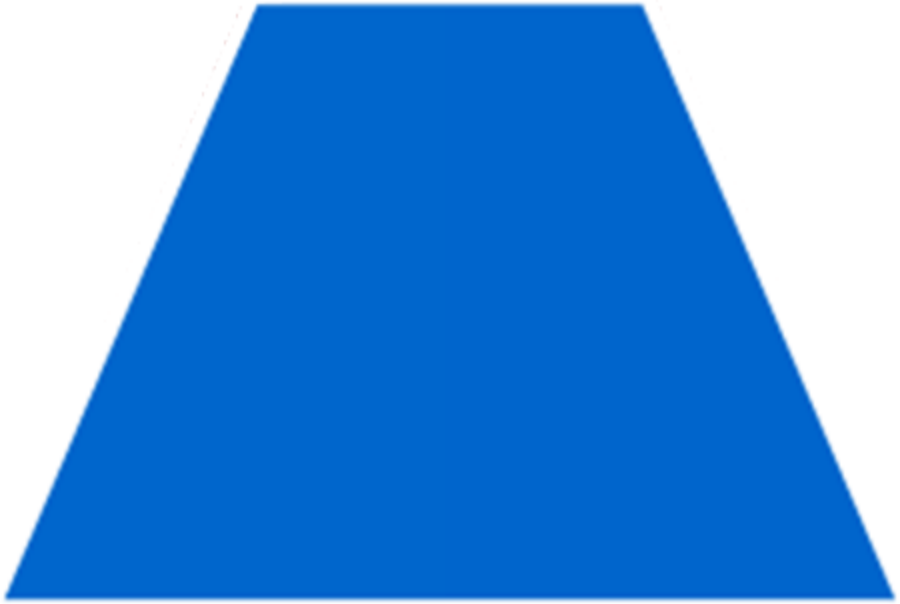

NARIŠI JIH IN KLIKNI NA PRAVILNI ODGOVOR.

0

1

2

LIK IMA SAMO 1 SIMETRALO.

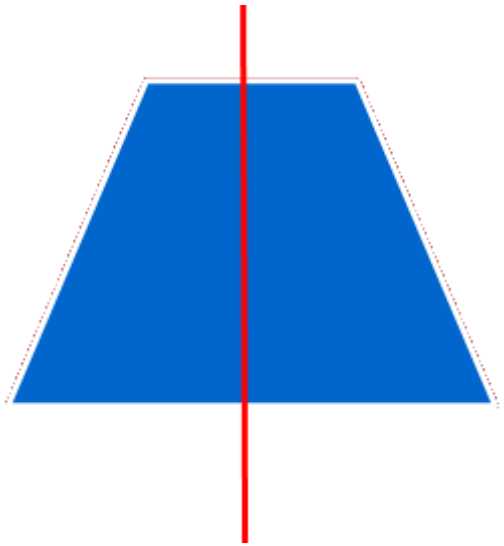

KOLIKO SIMETRAL IMA SPODNJI LIK?

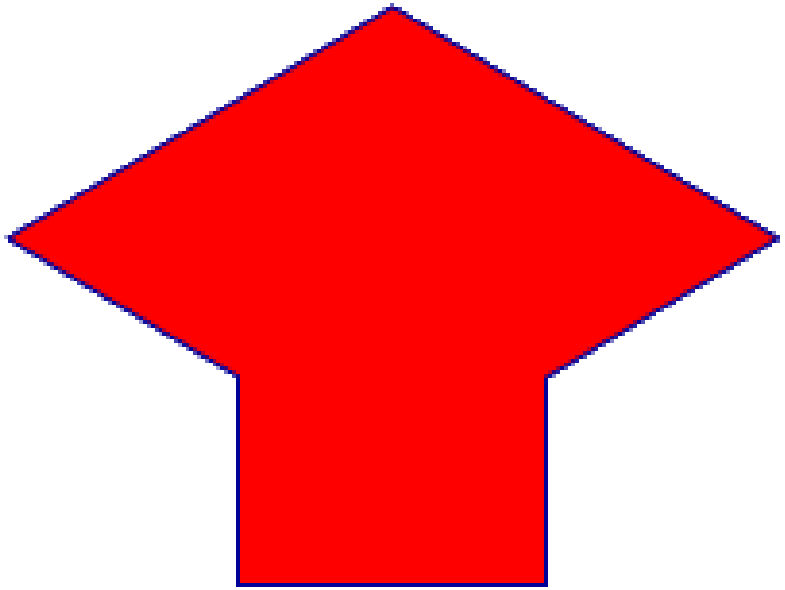

NARIŠI JIH IN KLIKNI NA PRAVILNI ODGOVOR.

0

1

2

LIK IMA SAMO 1 SIMETRALO.

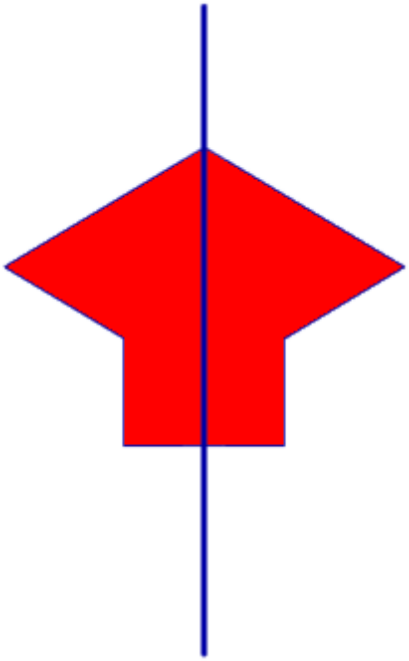

KOLIKO SIMETRAL IMA SPODNJI LIK?

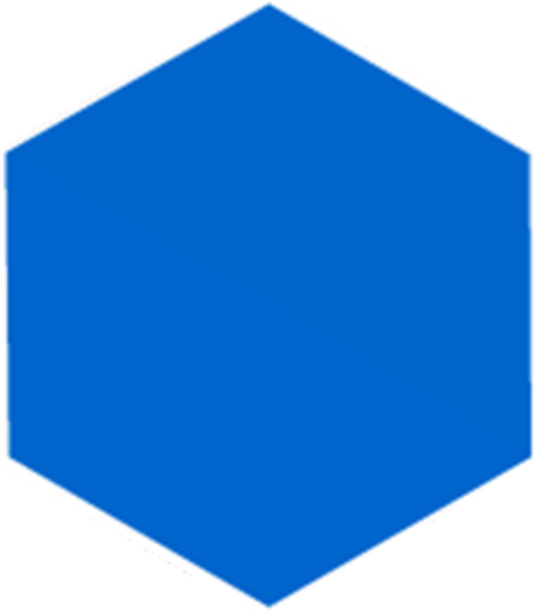

NARIŠI JIH IN KLIKNI NA PRAVILNI ODGOVOR.

2

3

6

LIK IMA 6 SIMETRAL.

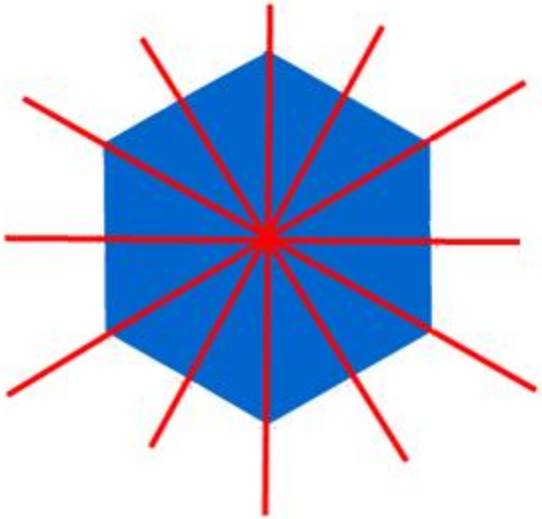

KOLIKO SIMETRAL IMA SPODNJI LIK?

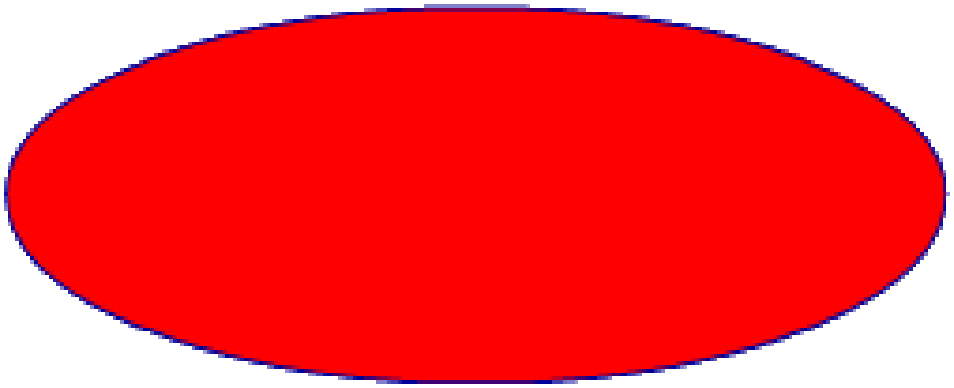

NARIŠI JIH IN KLIKNI NA PRAVILNI ODGOVOR.

1

2

3

LIK IMA 2 SIMETRALI.

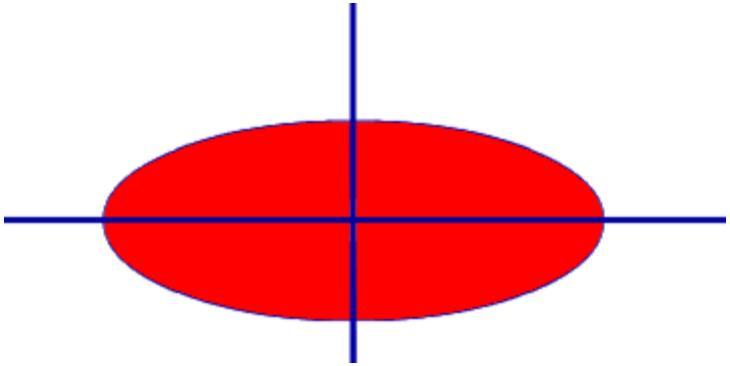

KOLIKO SIMETRAL IMA SPODNJI LIK?

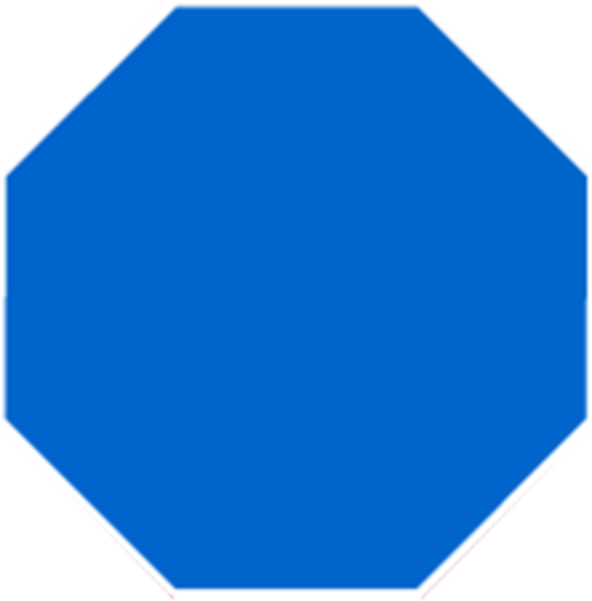

NARIŠI JIH IN KLIKNI NA PRAVILNI ODGOVOR.

2

4

8

LIK IMA 8 SIMETRAL.

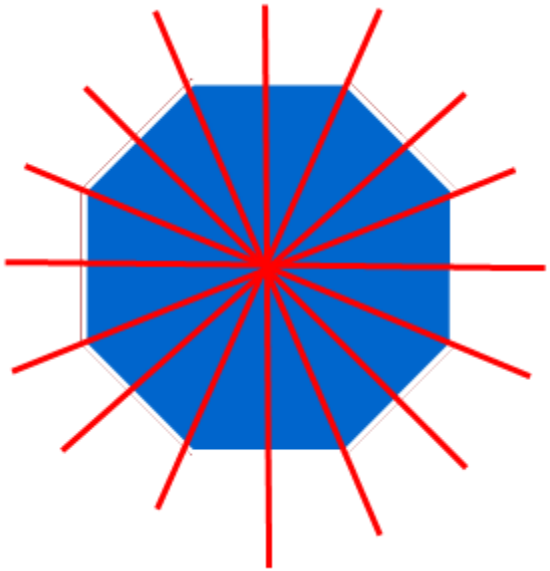

KOLIKO SIMETRAL IMA SPODNJI LIK?

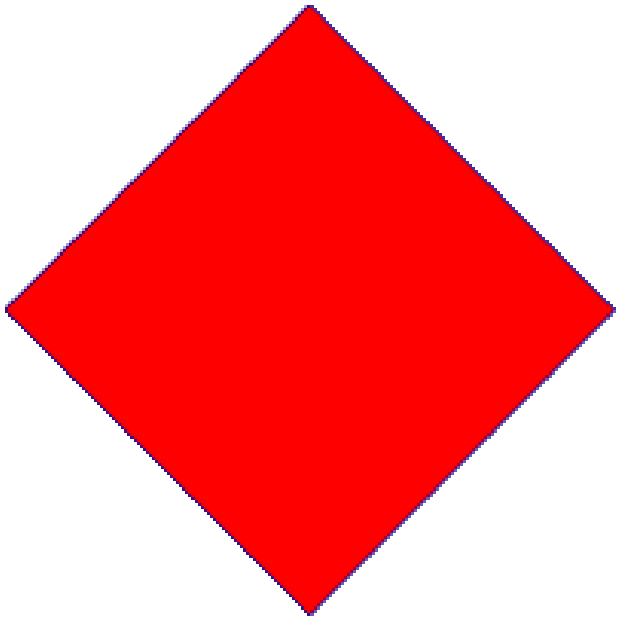

NARIŠI JIH IN KLIKNI NA PRAVILNI ODGOVOR.

1

2

4

LIK IMA 4 SIMETRALE.

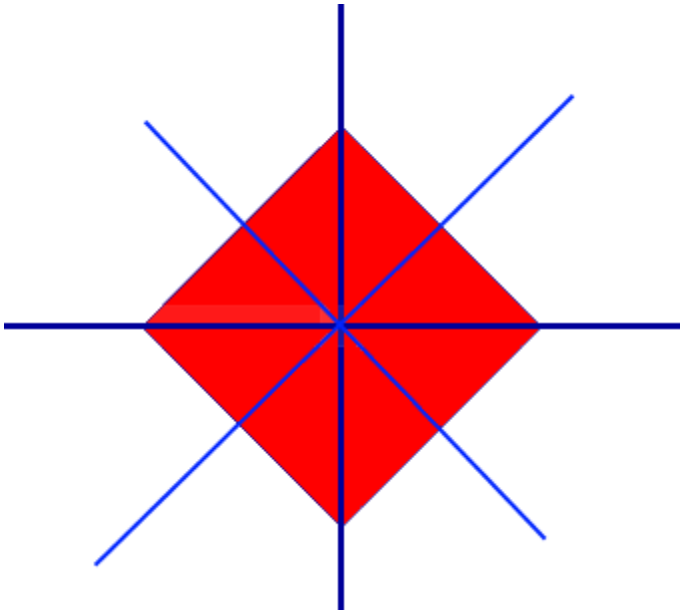

KOLIKO SIMETRAL IMA SPODNJI LIK?

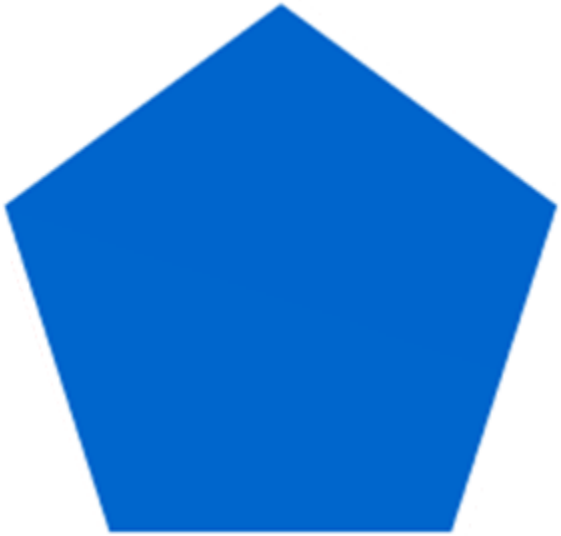

NARIŠI JIH IN KLIKNI NA PRAVILNI ODGOVOR.

1

3

5

LIK IMA 5 SIMETRAL.

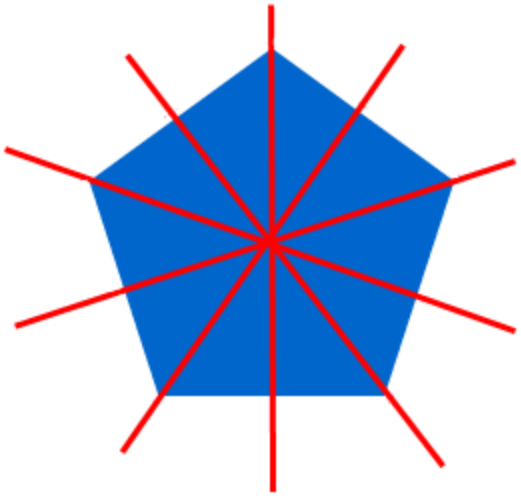

KOLIKO SIMETRAL IMA SPODNJI LIK?

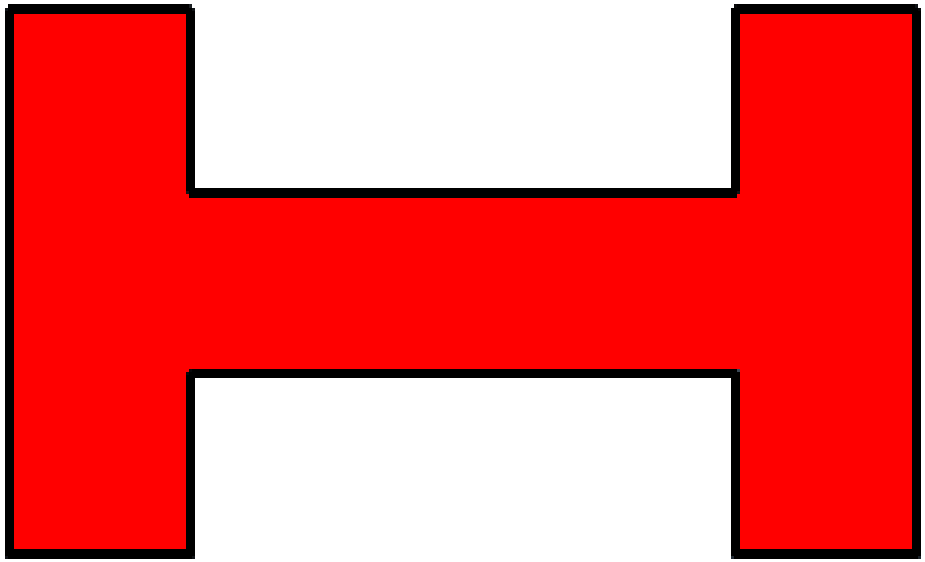

NARIŠI JIH IN KLIKNI NA PRAVILNI ODGOVOR.

1

2

3

LIK IMA 2 SIMETRALI.

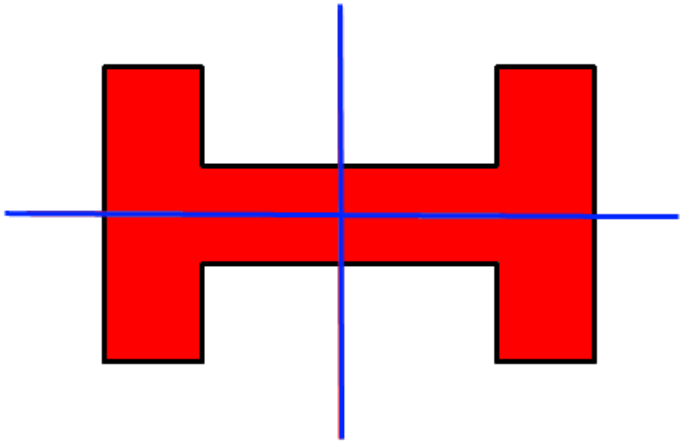

KOLIKO SIMETRAL IMA SPODNJI LIK?

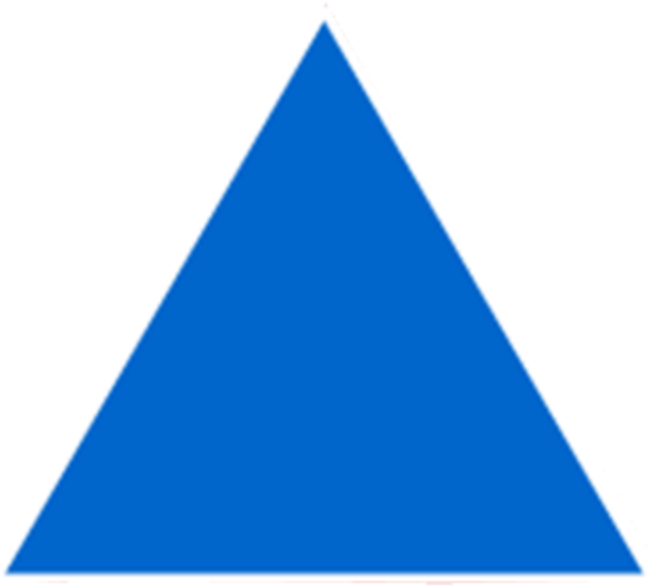

NARIŠI JIH IN KLIKNI NA PRAVILNI ODGOVOR.

0

1

3

LIK IMA 3 SIMETRALE.

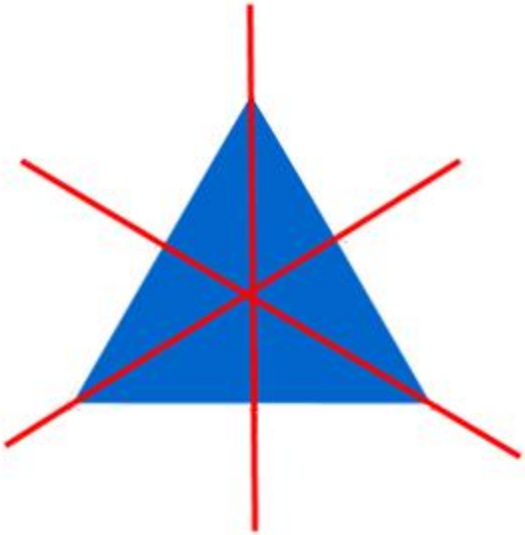

KOLIKO SIMETRAL IMA SPODNJI LIK?

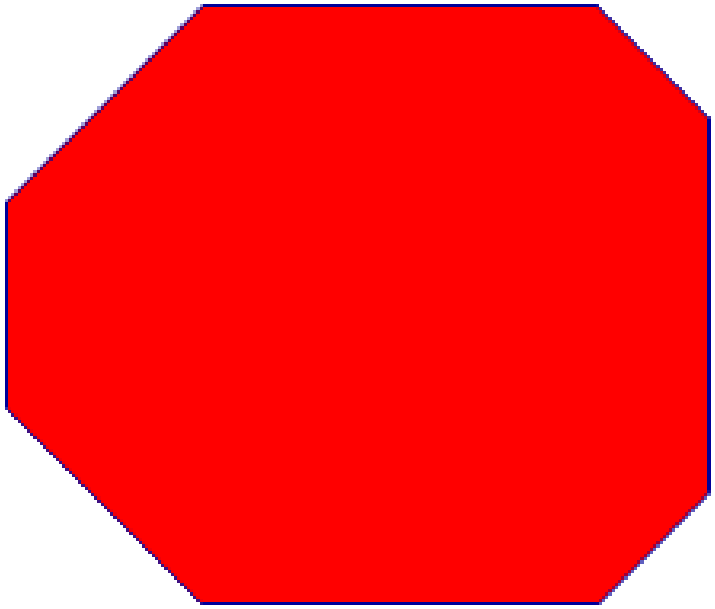

NARIŠI JIH IN KLIKNI NA PRAVILNI ODGOVOR.

0

1

2

LIK IMA SAMO 1 SIMETRALO.

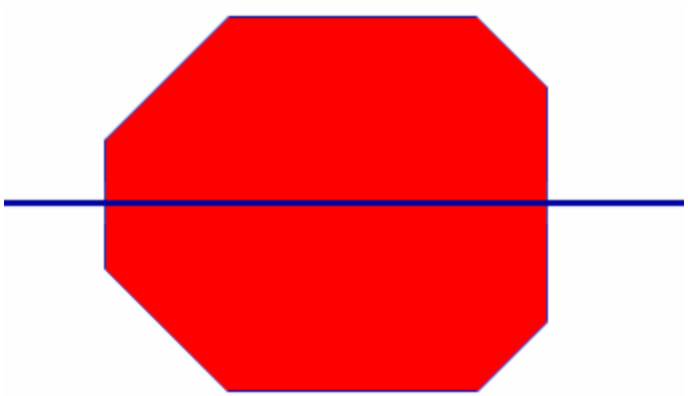

KOLIKO SIMETRAL IMA SPODNJI LIK?

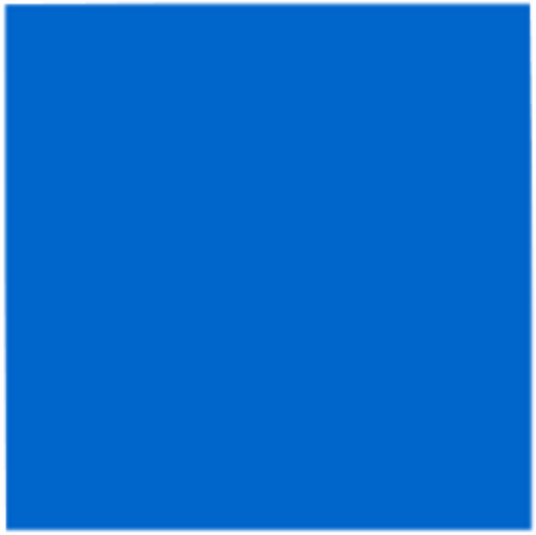

NARIŠI JIH IN KLIKNI NA PRAVILNI ODGOVOR.

1

2

4

LIK IMA 4 SIMETRALE.

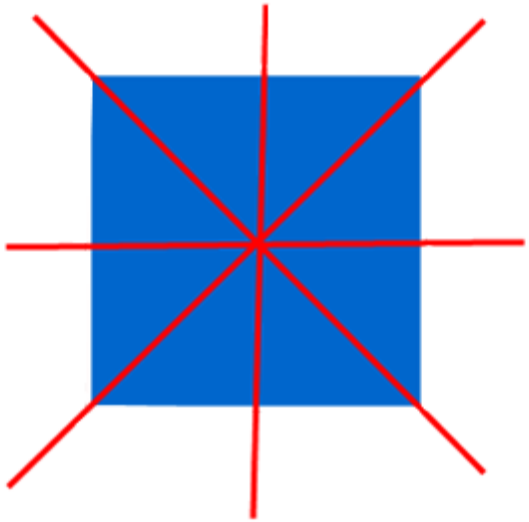

KOLIKO SIMETRAL IMA SPODNJI LIK?

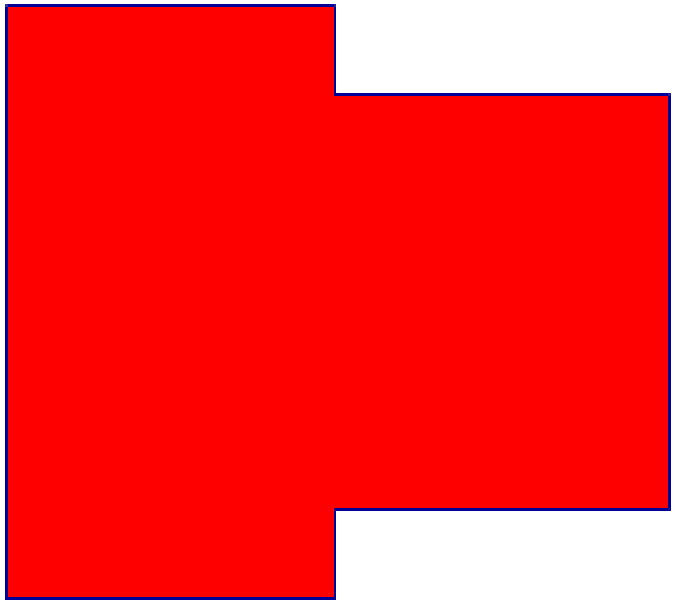

NARIŠI JIH IN KLIKNI NA PRAVILNI ODGOVOR.

1

2

3

LIK IMA SAMO 1 SIMETRALO.

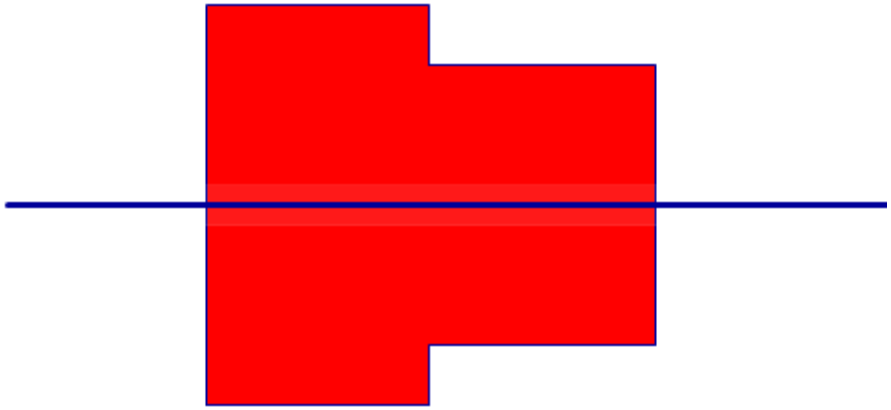

KOLIKO SIMETRAL IMA SPODNJI LIK?

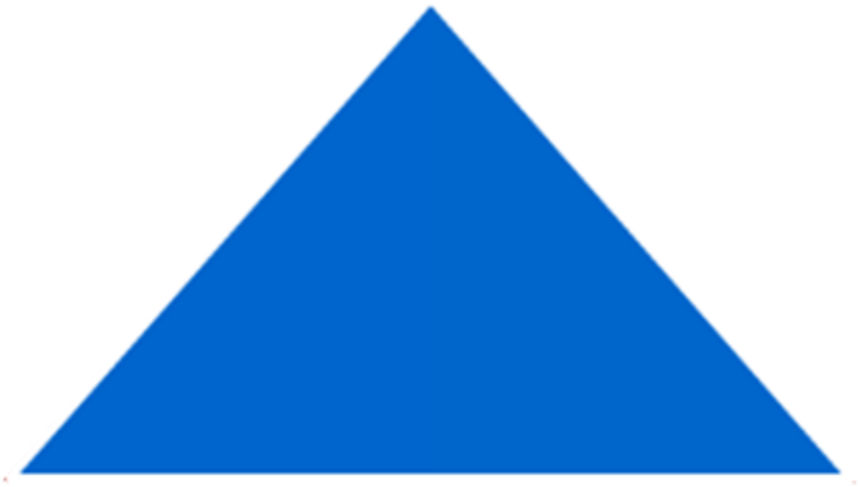

NARIŠI JIH IN KLIKNI NA PRAVILNI ODGOVOR.

1

2

3

LIK IMA SAMO 1 SIMETRALO.

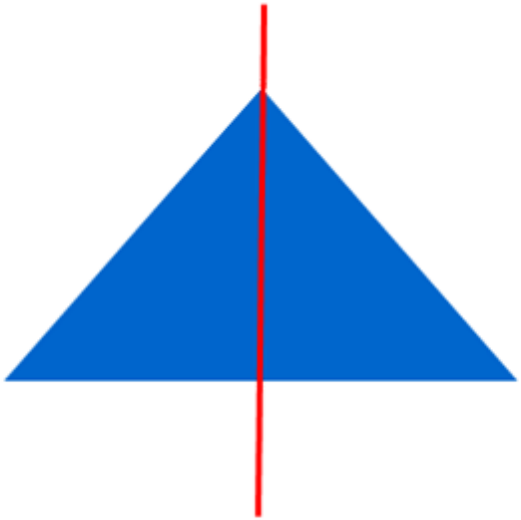

KOLIKO SIMETRAL IMA SPODNJI LIK?

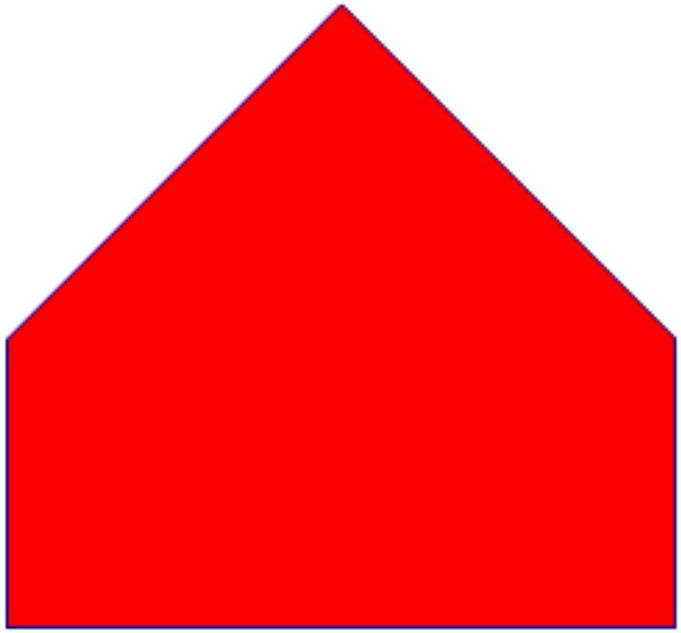

NARIŠI JIH IN KLIKNI NA PRAVILNI ODGOVOR.

0

1

2

LIK IMA SAMO 1 SIMETRALO.

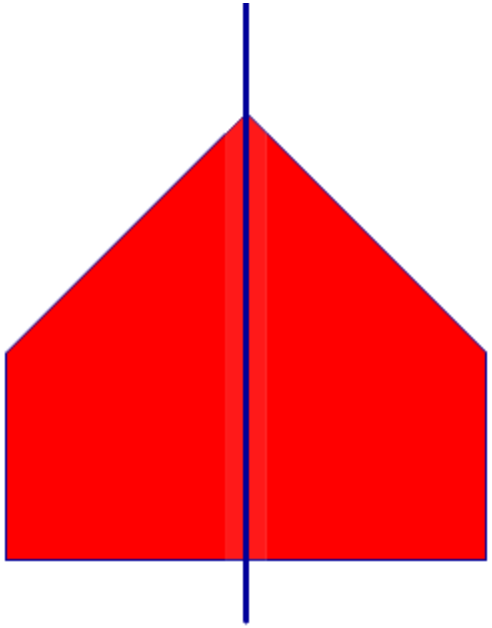

KOLIKO SIMETRAL IMA SPODNJI LIK?

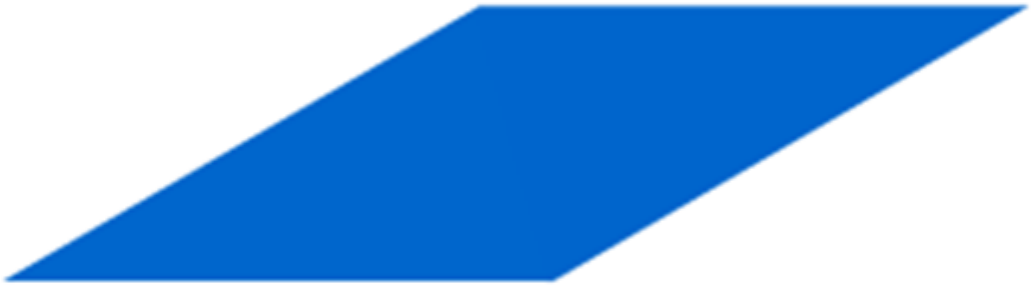

NARIŠI JIH IN KLIKNI NA PRAVILNI ODGOVOR.

0

1

2

LIK IMA 2 SIMETRALI.

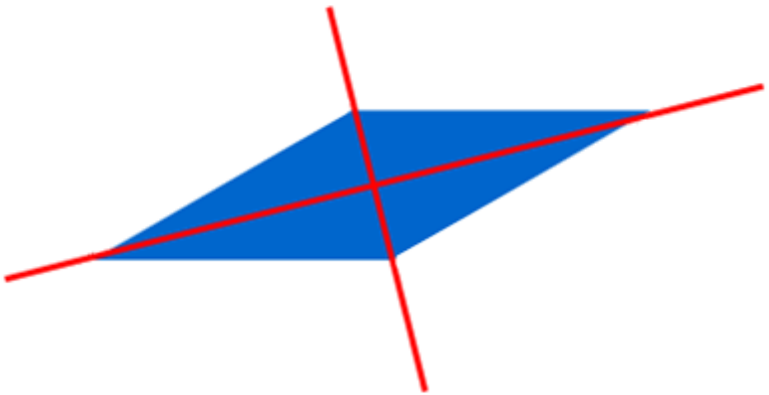

KOLIKO SIMETRAL IMA SPODNJI LIK?

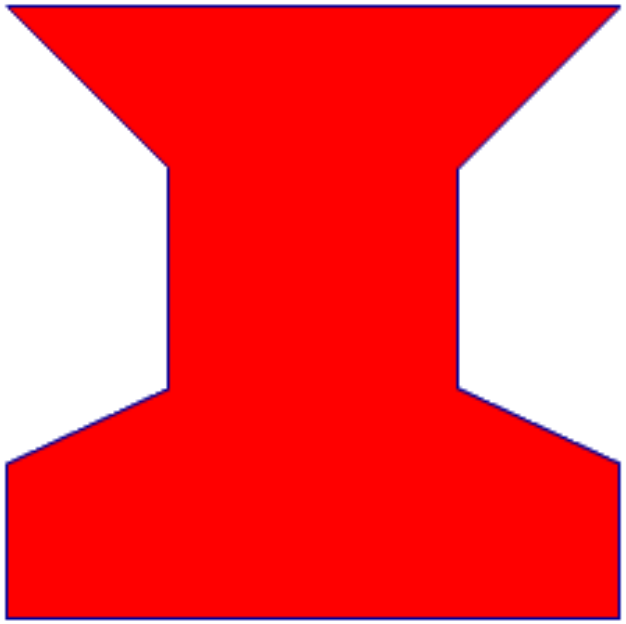

NARIŠI JIH IN KLIKNI NA PRAVILNI ODGOVOR.

1

2

4

LIK IMA SAMO 1 SIMETRALO.

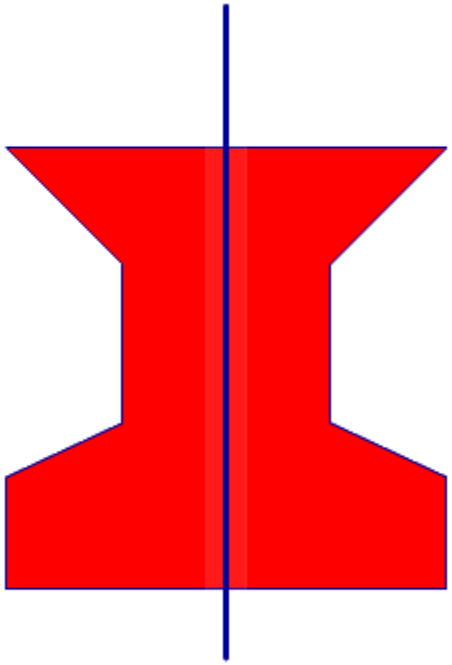

KOLIKO SIMETRAL IMA SPODNJI LIK?

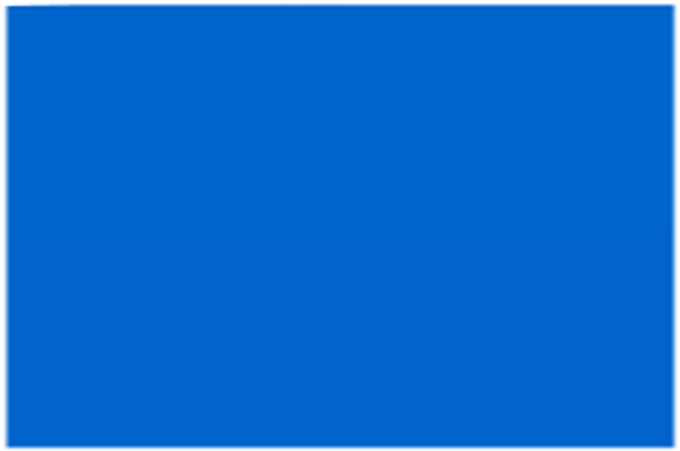

NARIŠI JIH IN KLIKNI NA PRAVILNI ODGOVOR.

1

2

4

LIK IMA 2 SIMETRALI.

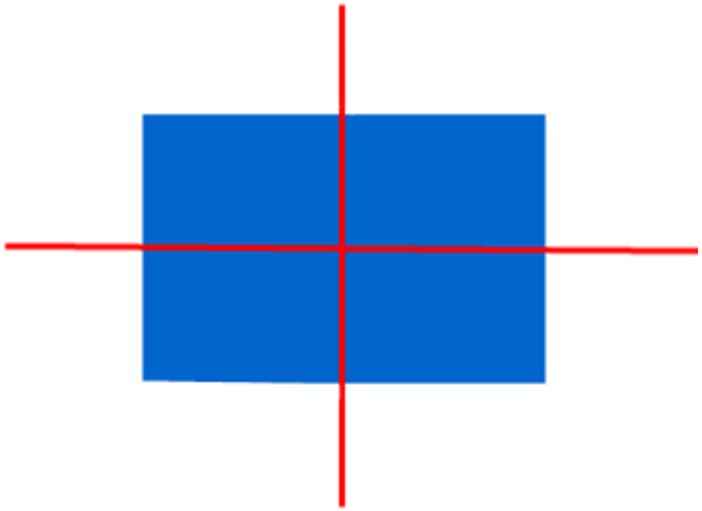

KOLIKO SIMETRAL IMA SPODNJI LIK?

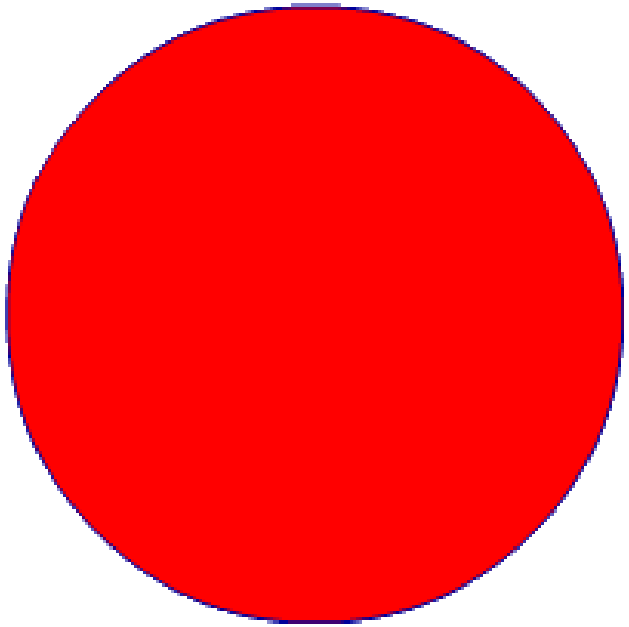

NARIŠI JIH IN KLIKNI NA PRAVILNI ODGOVOR.

0

4

nešteto

LIK IMA NEŠTETO SIMETRAL.

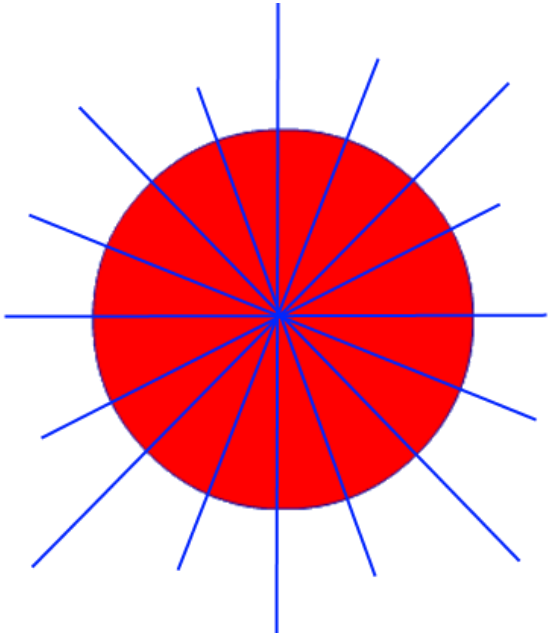